Zadanie 8

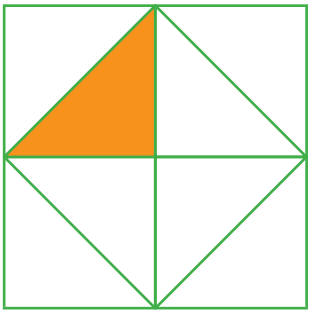

Wykonaj działania. Znajdź wyniki na rysunku i pokoloruj trójkąty według kodu.

2	15	9	12
6	14	1	20
10	3	16	8
5	7	18	4

15 : 3

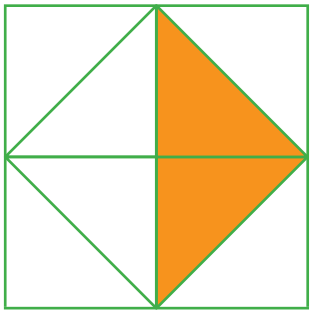

20 : 10

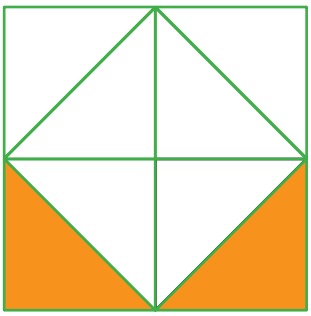

16 : 4

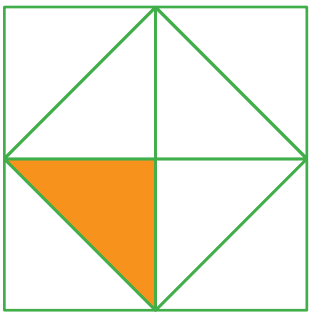

8 : 1